M M	Name:	Datum:

Achsensymmetrie

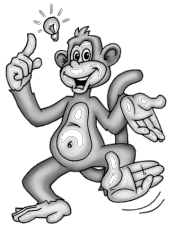

1 Zeichne in die Figuren die Symmetrieachse(n) richtig ein!

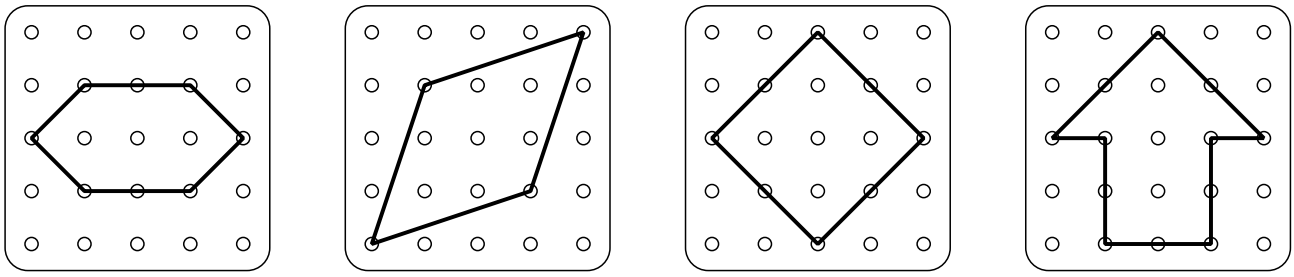

2 Erfinde eigene symmetrische Figuren. Zeichne die Symmetrieachse(n) richtig ein!

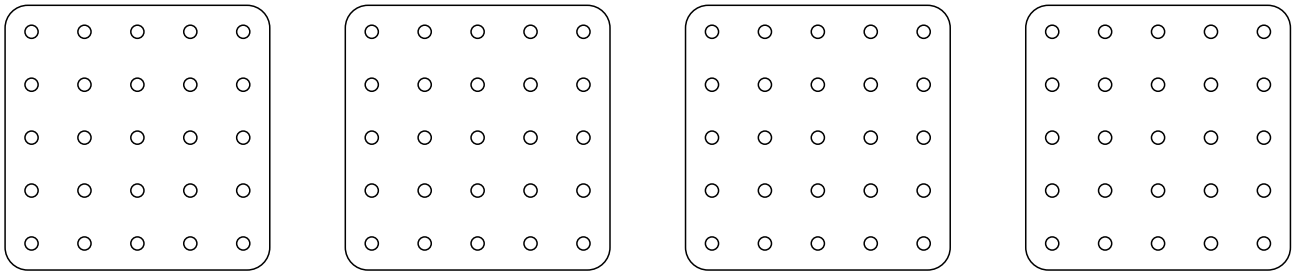

3 Ergänze die Figuren richtig. Überprüfe mit dem Spiegel!!

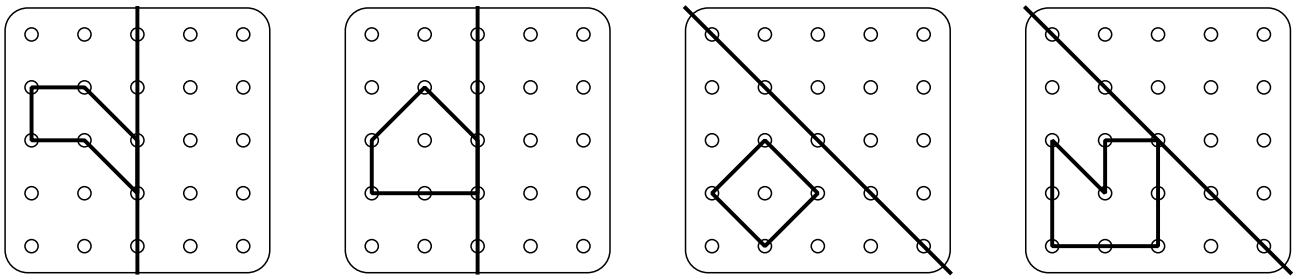

4 Zeichne die Symmetrieachse ein!

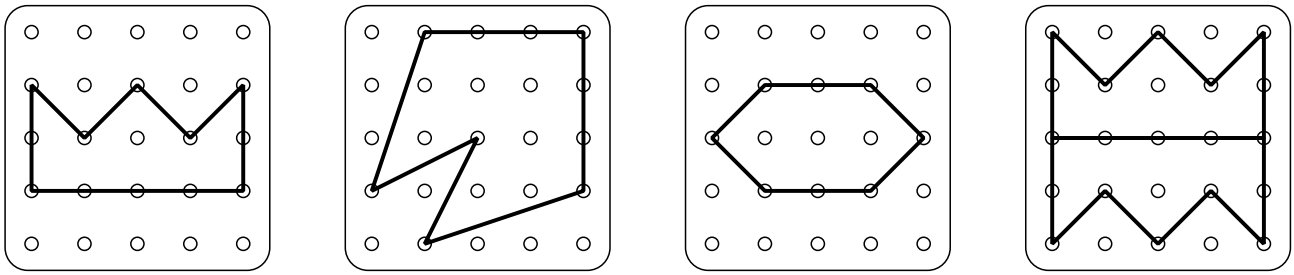

Dieses Arbeitsblatt wurde mit dem Worksheet Crafter erstellt (www.worksheetcrafter.com). Es darf gerne verändert, weitergegeben und geteilt werden!